Hari :_____ Tarikh :_____

PECAHAN

TAHUN 1

NAMA :_____

TAHUN :_____

Hari :_____ Tarikh :_____

Warnakan $\frac{1}{2}$

$$\frac{1}{2}$$

1)

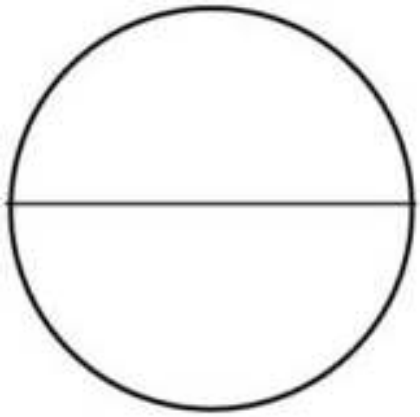

2)

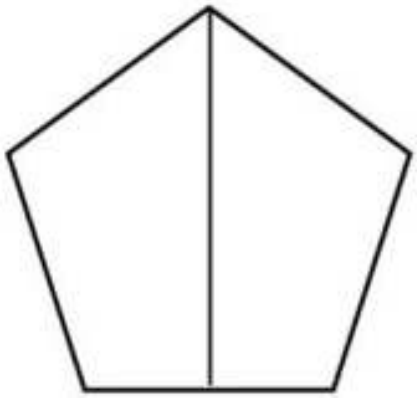

3)

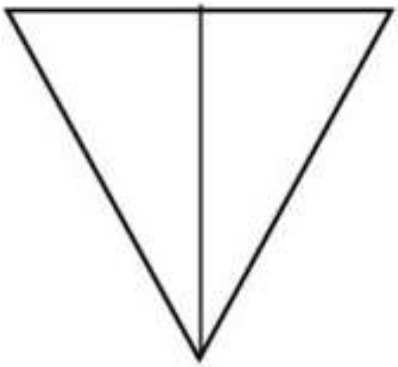

4)

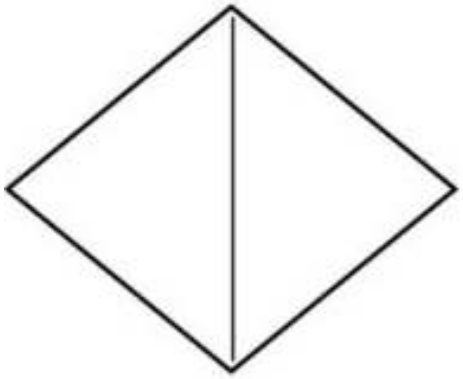

5)

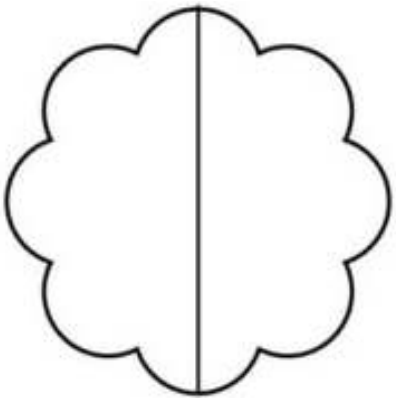

6)

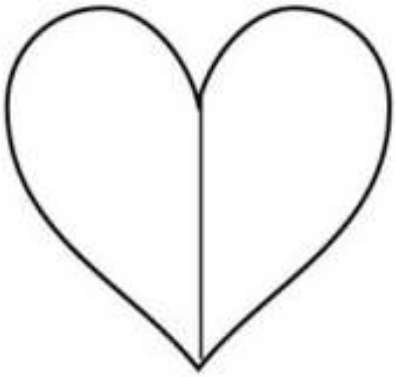

Hari :_____ Tarikh :_____

Warnakan $\frac{1}{4}$

$\frac{1}{4}$

1)

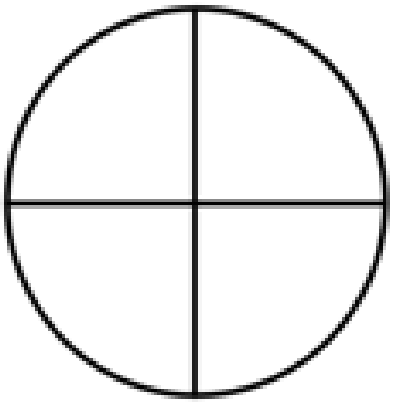

2)

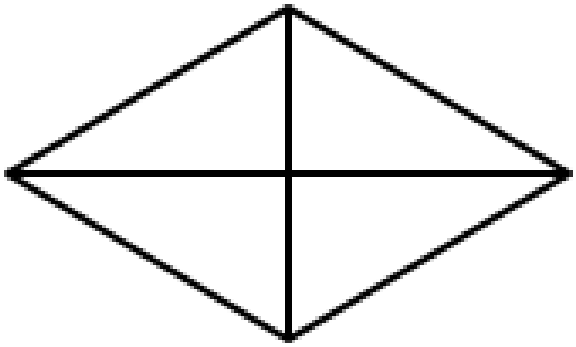

3)

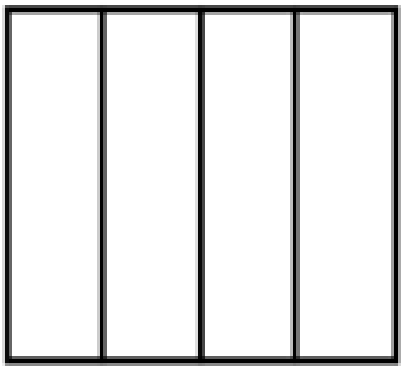

4)

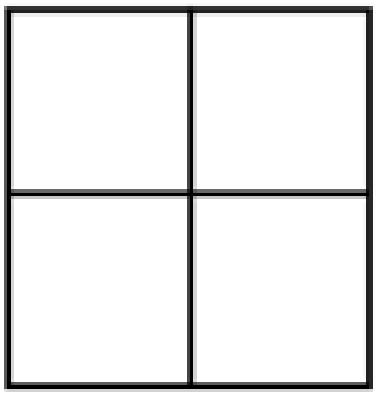

5)

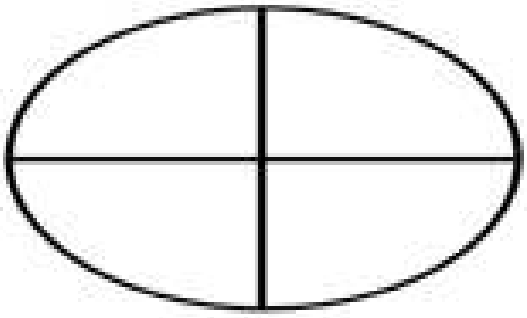

6)

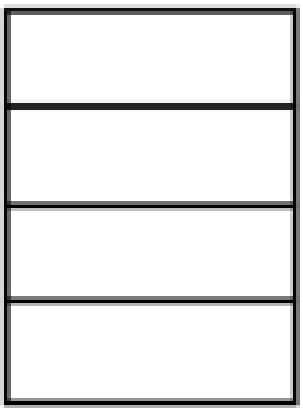

Hari :_____ Tarikh :_____

Warnakan satu perdua

satu perdua

1)

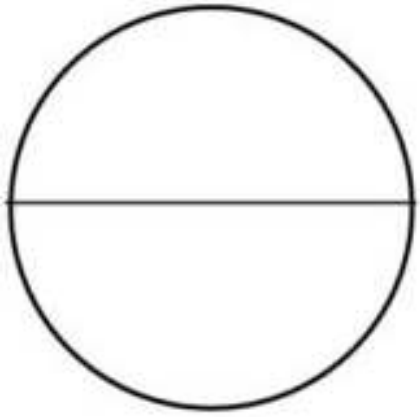

2)

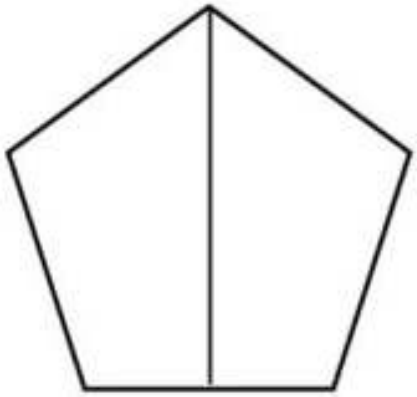

3)

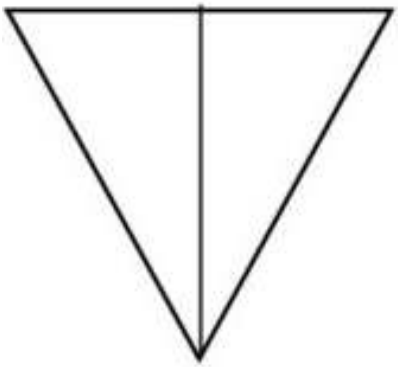

4)

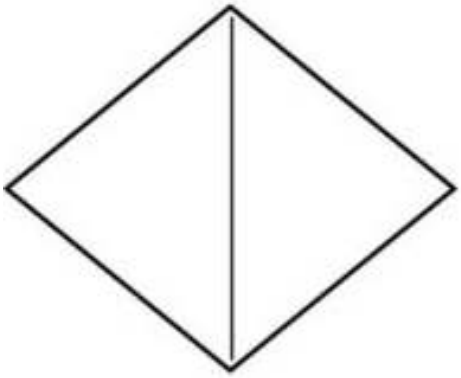

5)

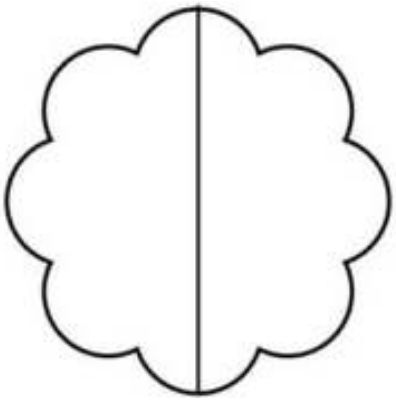

6)

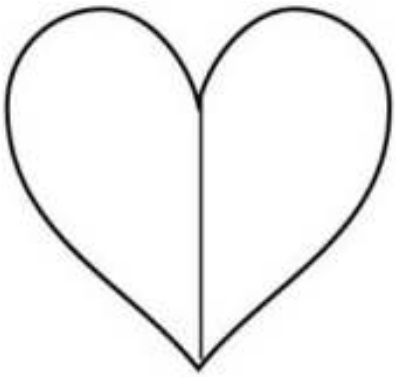

Hari :_____ Tarikh :_____

Warnakan satu perempat

satu perempat

1)

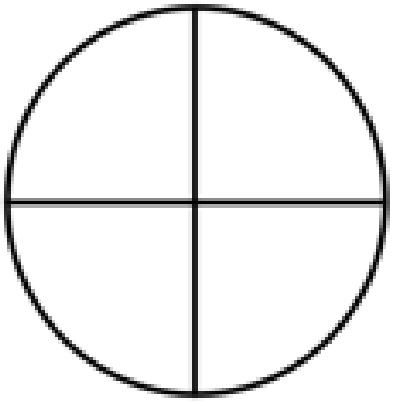

2)

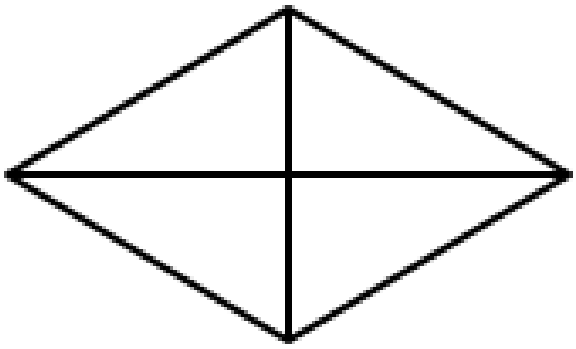

3)

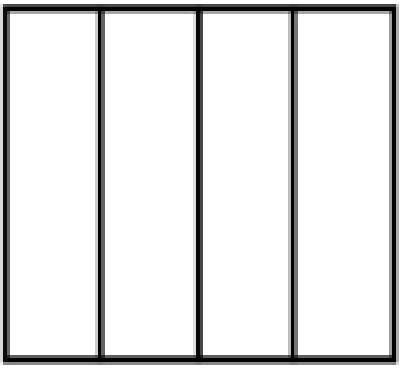

4)

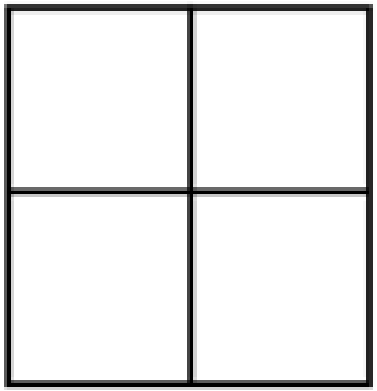

5)

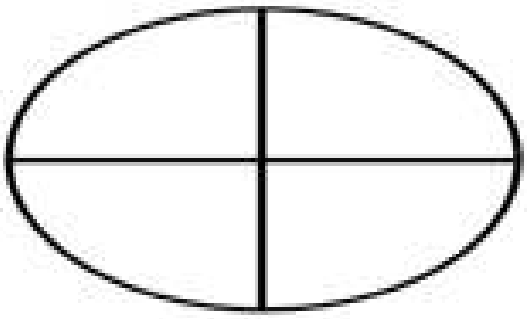

6)

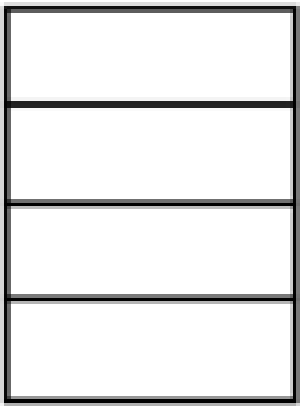

Hari :_____ Tarikh :_____

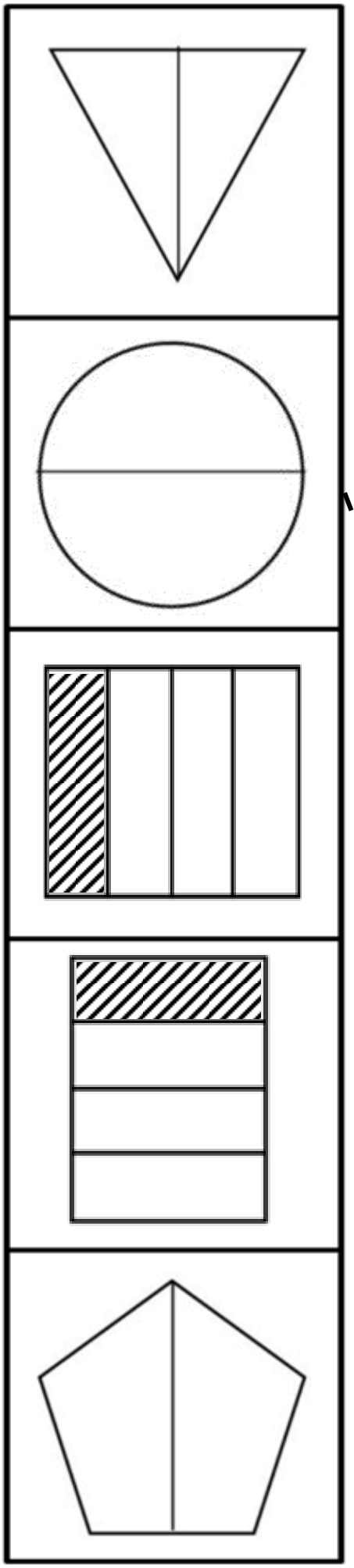

Padankan jawapan yang betul

$\frac{1}{4}$

$\frac{1}{2}$

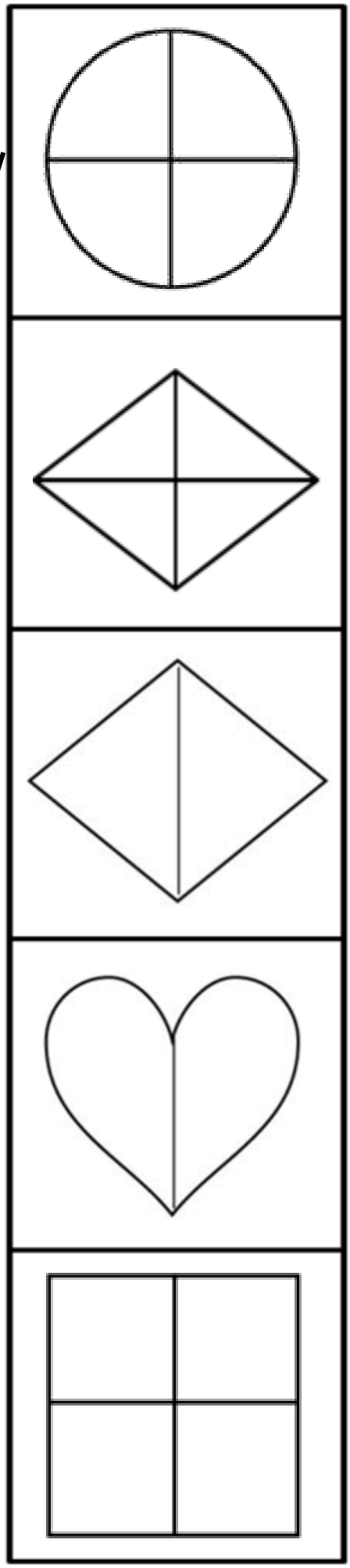

Hari :_____ Tarikh :_____

Warnakan pecahan yang betul

1)

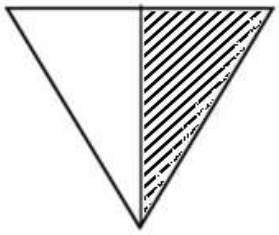

$\frac{1}{2}$ $\frac{1}{4}$

2)

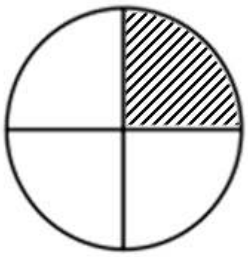

$\frac{1}{2}$ $\frac{1}{4}$

3)

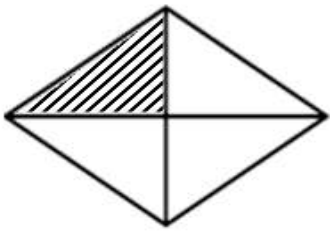

$\frac{1}{2}$ $\frac{1}{4}$

4)

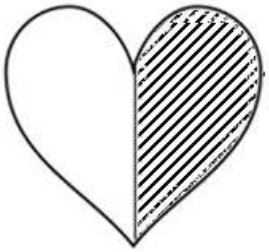

$\frac{1}{2}$ $\frac{1}{4}$

5)

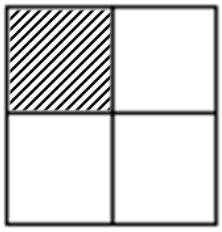

$\frac{1}{2}$ $\frac{1}{4}$

6)

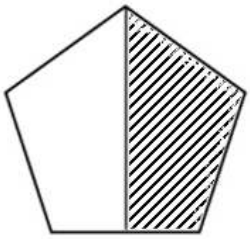

$\frac{1}{2}$ $\frac{1}{4}$

7)

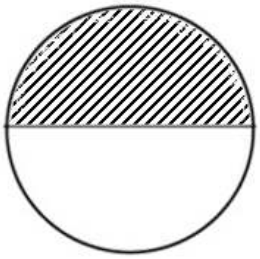

$\frac{1}{2}$ $\frac{1}{4}$

8)

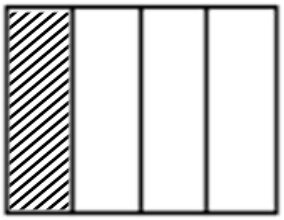

$\frac{1}{2}$ $\frac{1}{4}$

Hari :_____ Tarikh :_____

Tulis 'satu perdua' atau 'satu perempat

1)

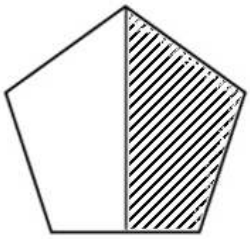

2)

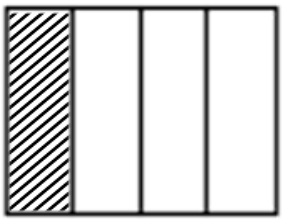

3)

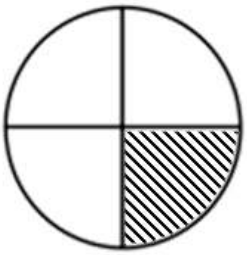

4)

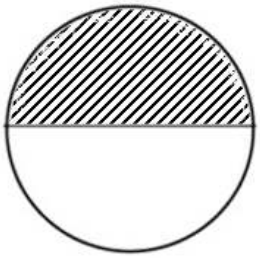

5)

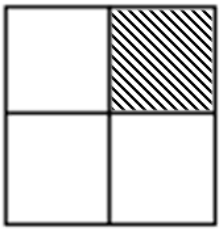

6)

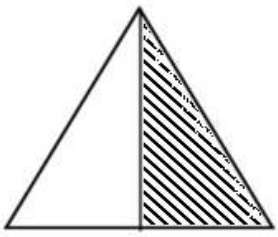

7)

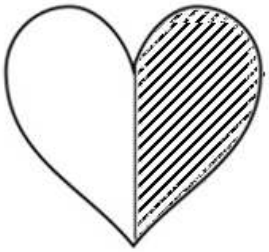

8)

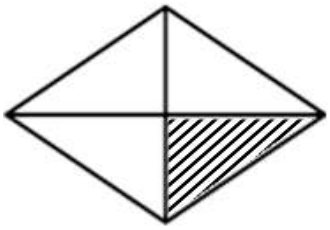

Hari :_____ Tarikh :_____

Tulis 'satu perdua' atau 'satu perempat

1)

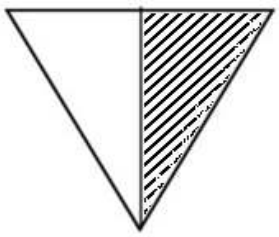

2)

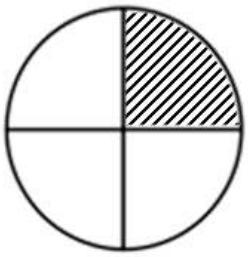

3)

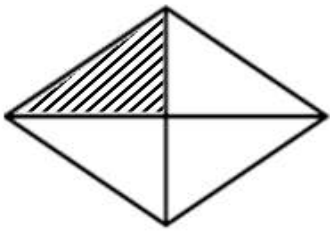

4)

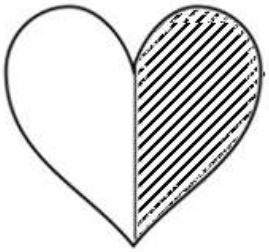

5)

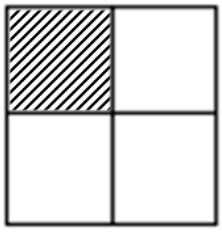

6)

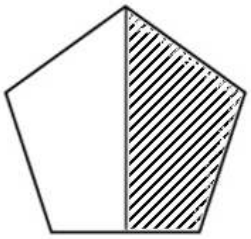

7)

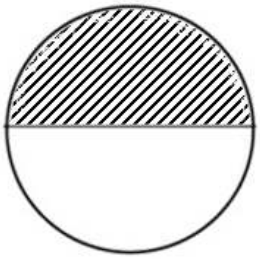

8)

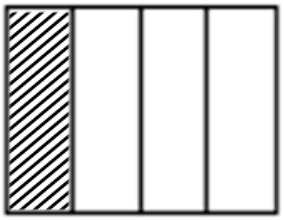

Hari :_____ Tarikh :_____

Padankan

1) $\frac{1}{2}$	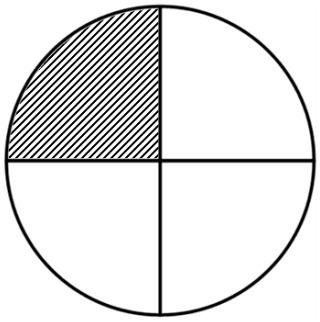
2) $\frac{1}{6}$	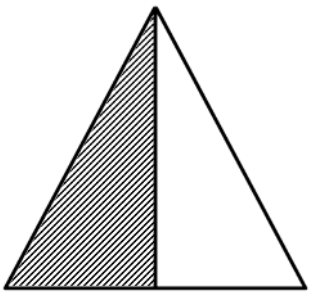
3) $\frac{1}{4}$	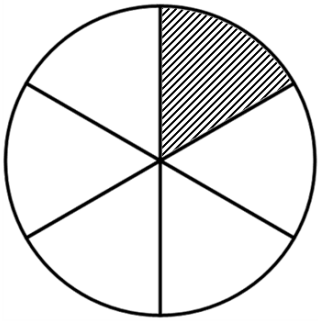
4) $\frac{1}{3}$	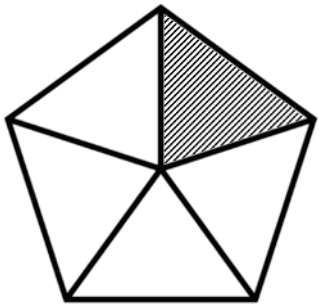
5) $\frac{1}{5}$	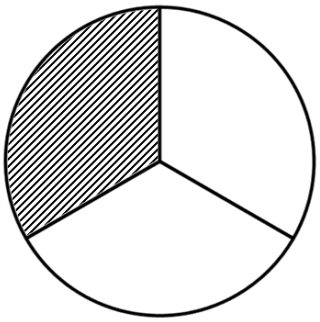

Hari :_____ Tarikh :_____

Padankan

1) $\frac{2}{3}$	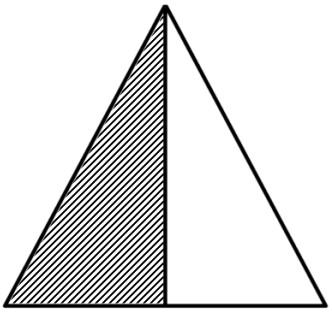
2) $\frac{1}{2}$	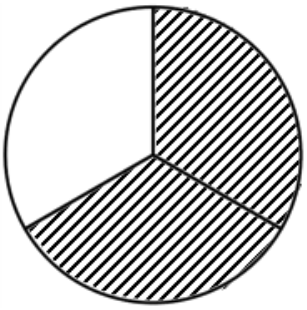
3) $\frac{2}{5}$	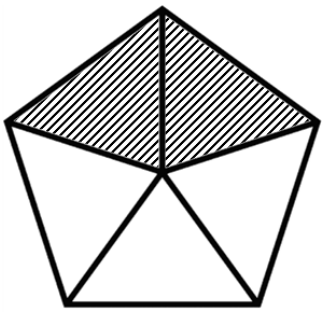
4) $\frac{3}{4}$	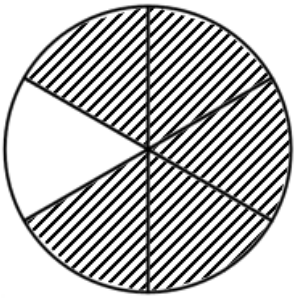
5) $\frac{5}{6}$	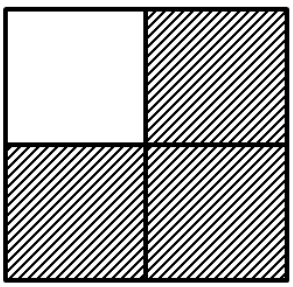

Hari :_____ Tarikh :_____

Padankan

dua pertiga	lima perenam	dua perlima
satu perdua	tiga perempat	

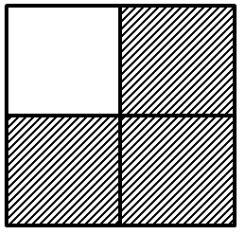	
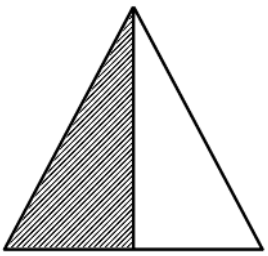	
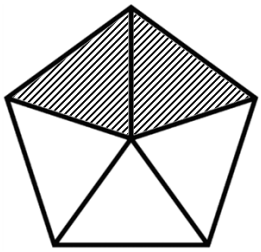	
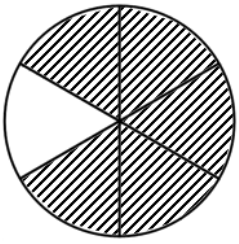	
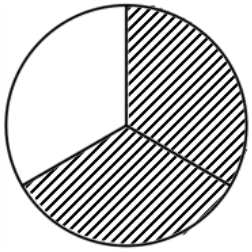	